Counting On!

There are _____ cubes under the mat. How many squares are there altogether?

20

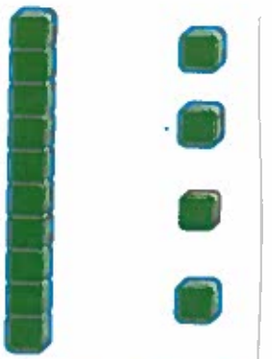

36

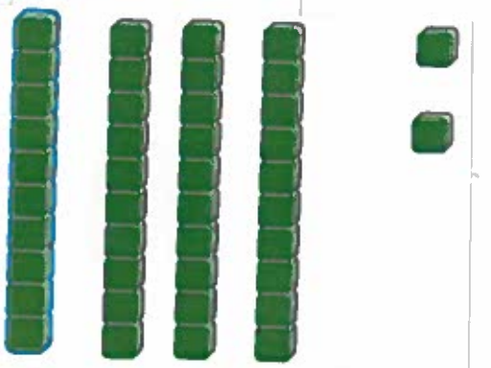

76

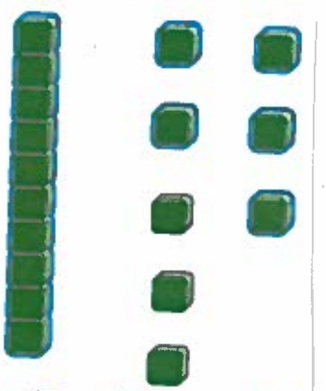

57

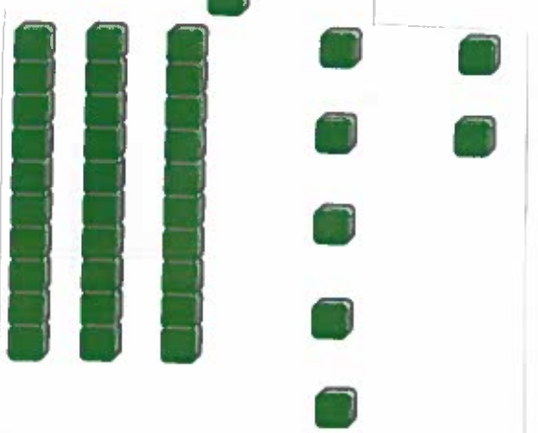